GK-M3-Lesson 18

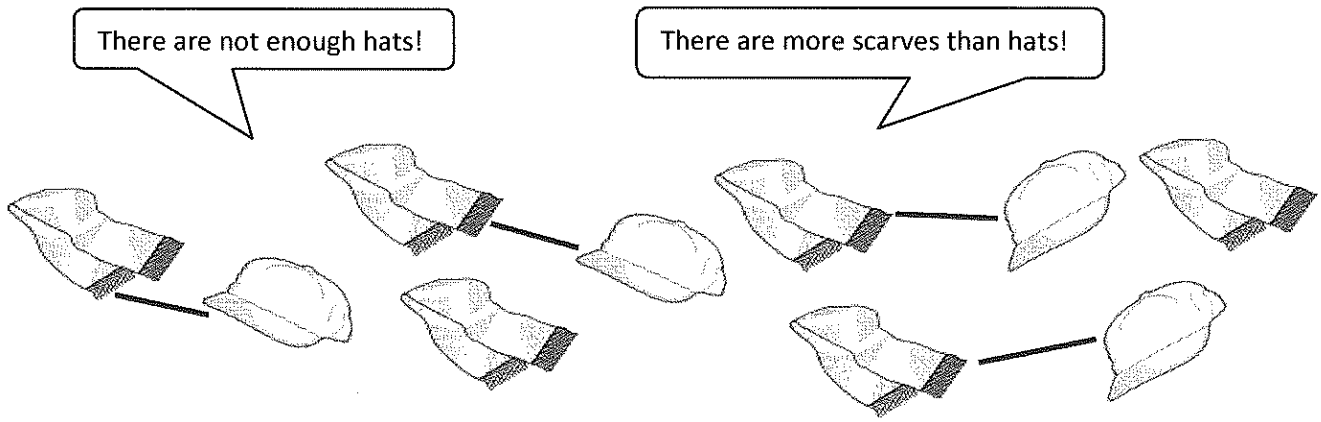

Draw straight lines with your ruler to see if there are enough hats for the scarves.

Are there more 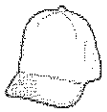 or 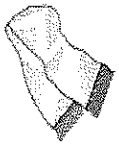 ?

There were 2 scarves left over!

Write the number of 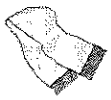 6 .

These sets are not the same!
There are 4 hats and 6 scarves!

©2015 Great Minds. eureka-math.org
GK-M3-HWH-1.3.0-09.2015

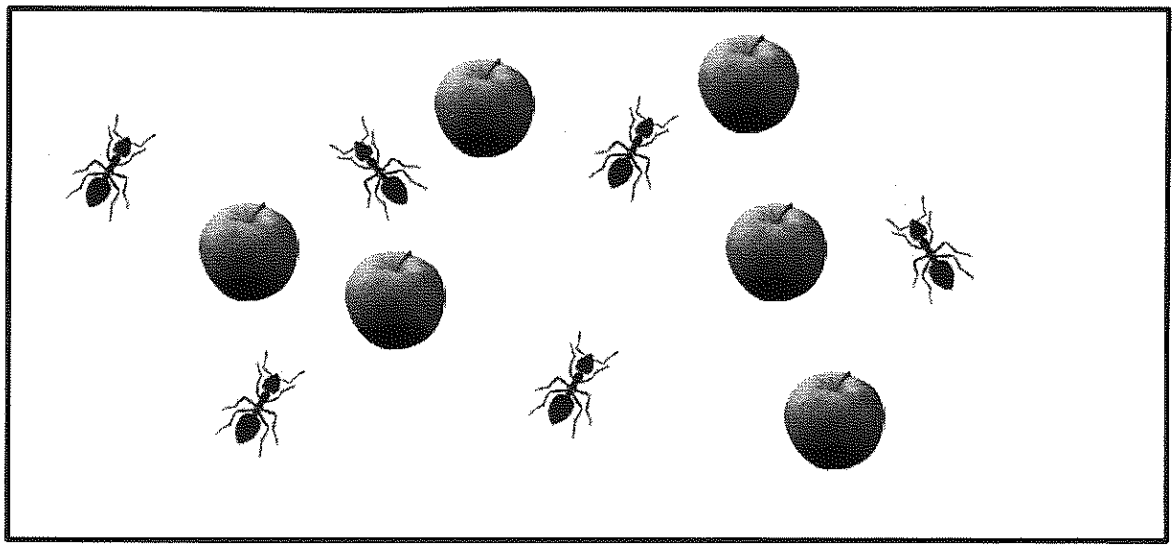

Write the number of 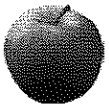 . 6

Write the number of 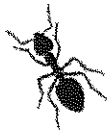 . 6

Are there the same number of 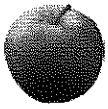 as 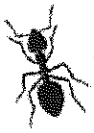 ? Circle Yes or No.

There are enough apples for each ant!

First I counted 6 apples. Then I counted 6 ants. These sets are the same!

EUREKA MATH

©2015 Great Minds. eureka-math.org
GK-M3-HWH-1.3.0-09.2015