GK-M5-Lesson 15

Count the Say Ten way. Write the missing numbers.

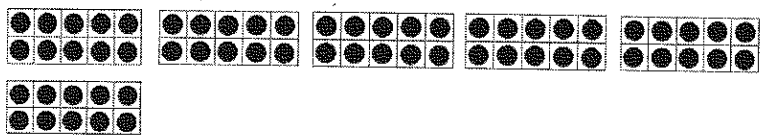	60	6 tens
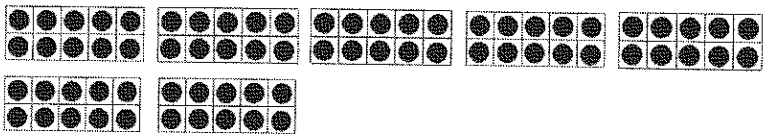	70	7 tens
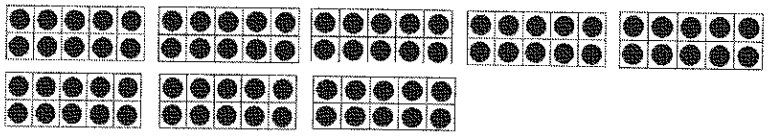	80	8 tens
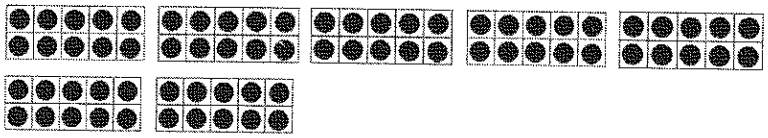	70	7 tens
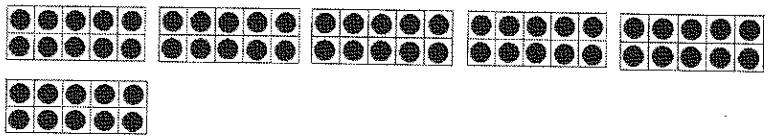	60	6 tens

I can count by tens and the Say Ten way! I count the ten-frames first. There are 6 ten-frames, so that is 6 tens. 6 tens is the same as 60.

©2015 Great Minds. eureka-math.org
GK-M5-HWH-1.3.0-10.2015